Keeping Scales Balanced

Name:

The scales below are balanced. Use the scales to answer each question.

1)

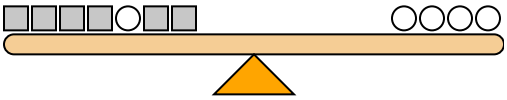

If you added 5 circles to the right side, how many squares would you have to add to the left side to keep it balanced?

2)

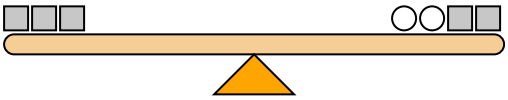

If you added 3 squares to the left side, how many circles would you have to add to the right side to keep it balanced?

3)

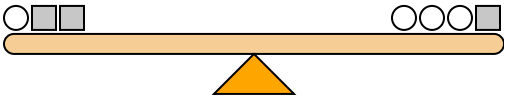

If you added 3 squares to the right side, how many circles would you have to add to the left side to keep it balanced?

4)

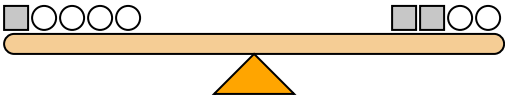

If you added 4 circles to the left side, how many squares would you have to add to the right side to keep it balanced?

5)

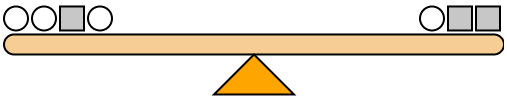

If you added 6 circles to the right side, how many squares would you have to add to the left side to keep it balanced?

6)

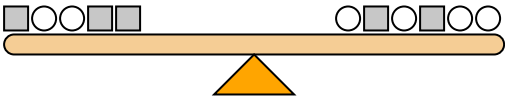

If you added 5 squares to the right side, how many circles would you have to add to the left side to keep it balanced?

7)

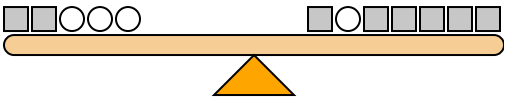

If you added 6 squares to the right side, how many circles would you have to add to the left side to keep it balanced?

8)

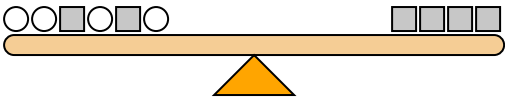

If you added 3 squares to the right side, how many circles would you have to add to the left side to keep it balanced?

9)

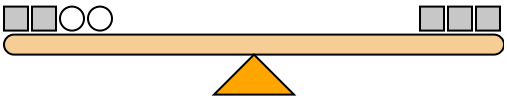

If you added 2 squares to the right side, how many circles would you have to add to the left side to keep it balanced?

10)

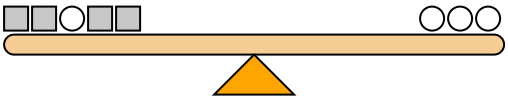

If you added 8 squares to the left side, how many circles would you have to add to the right side to keep it balanced?

Answers

1. _____
2. _____
3. _____
4. _____
5. _____
6. _____
7. _____
8. _____
9. _____
10. _____

1-10	90	80	70	60	50	40	30	20	10	0

Keeping Scales Balanced

Name: **Answer Key**

The scales below are balanced. Use the scales to answer each question.

1)

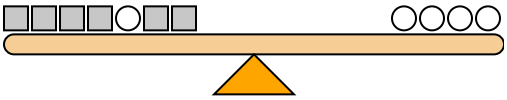

1+1+1+1+2+1+1 = 2+2+2+2

If you added 5 circles to the right side, how many squares would you have to add to the left side to keep it balanced?

2)

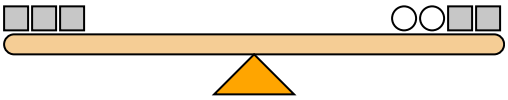

2+2+2 = 1+1+2+2

If you added 3 squares to the left side, how many circles would you have to add to the right side to keep it balanced?

3)

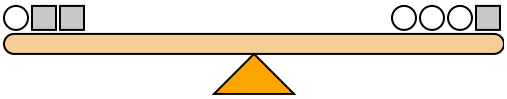

1+2+2 = 1+1+1+2

If you added 3 squares to the right side, how many circles would you have to add to the left side to keep it balanced?

4)

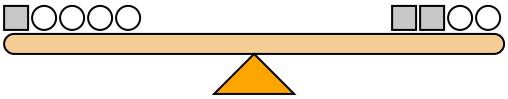

2+1+1+1+1 = 2+2+1+1

If you added 4 circles to the left side, how many squares would you have to add to the right side to keep it balanced?

5)

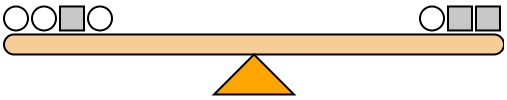

1+1+2+1 = 1+2+2

If you added 6 circles to the right side, how many squares would you have to add to the left side to keep it balanced?

6)

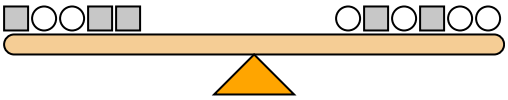

2+1+1+2+2 = 1+2+1+2+1+1

If you added 5 squares to the right side, how many circles would you have to add to the left side to keep it balanced?

7)

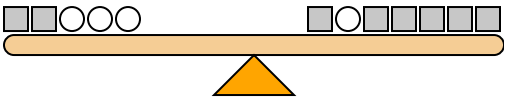

1+1+2+2+2 = 1+2+1+1+1+1+1

If you added 6 squares to the right side, how many circles would you have to add to the left side to keep it balanced?

8)

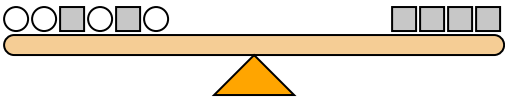

1+1+2+1+2+1 = 2+2+2+2

If you added 3 squares to the right side, how many circles would you have to add to the left side to keep it balanced?

9)

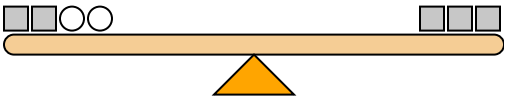

2+2+1+1 = 2+2+2

If you added 2 squares to the right side, how many circles would you have to add to the left side to keep it balanced?

10)

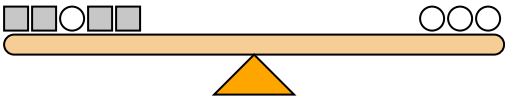

1+1+2+1+1 = 2+2+2

If you added 8 squares to the left side, how many circles would you have to add to the right side to keep it balanced?

Answers

1. **10**
2. **6**
3. **6**
4. **2**
5. **3**
6. **10**
7. **3**
8. **6**
9. **4**
10. **4**

1-10	90	80	70	60	50	40	30	20	10	0